Sub Code:NEE101

Paper Id: 120105 **Roll No:** | | | | | | | | | | | | |

B.TECH
(SEM I) OVER THEORY EXAMINATION 2019-20
BASIC ELECTRICAL ENGINEERING

Time: 3 Hours ***Total Marks: 100***

Note: Attempt all Sections. If require any missing data; then choose suitably.

SECTION A

1. Attempt *all* questions in brief. 2 x 10 = 20

a. State Max Power Transfer Theorem.
b. Determine the form factor of ac current i = 400 Sin (157t +π/6).
c. For ideal voltage & current source what will be the value of internal resistance.
d. Draw impedance diagram for capacitive circuit.
e. Define Reluctance, Flux Density in Magnetic circuit
f. Write Ideal Transformer conditions.
xplain different errors occur in measuring instruments.
/hat is phase sequence in a Balance 3-phase system?
n 6 pole lap connected armature has 860 conductors a flux 0.05 Wb per pole and speed of 360 m find generated e.m.f
/rite applications of single phase induction motor.

SECTION B

Attempt any *three* of the following: 10x3=30

a. Derive the equation from star to delta conversion.
b. Explain series Resonance. A circuit of a resistance of 10Ω, and inductance of 0.5 H and a variable capacitance n series across a 230 V, 50Hz supply. Calculate: (i) The value of capacitance to produce resonance (ii) The voltage across the capacitance and inductance (iii) The Q-factor of the circuit.
c. Explain similarities & dissimilarities between Magnetic circuit and electric circuit.
d. Explain 2 wattmeter methods to calculate 3 phase power. In the two wattmeter method of power measurement in a three phase circuit, the readings of the wattmeter's are 1000 W and 400 W. What is the total power and power factor of the load?
e. Why single phase induction motor is not self-starting machine? Explain any method of starting it.

SECTION C

3. Attempt any *one* part of the following: 10x1=10

a.

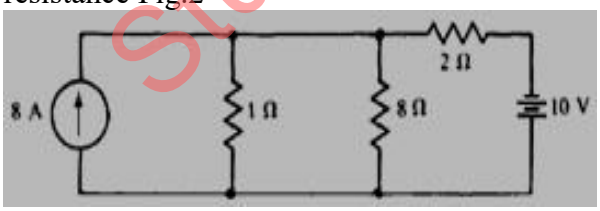

Fig.2

Explain superposition theorem & by using this theorem compute the current I in 1Ω resistance Fig.2

b.

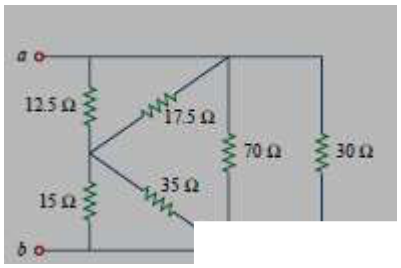

By using star- delta transformation Determine the effective resistance between terminals ab in the network.

downloaded from StudentSuvidha.com
Download all NOTES and PAPERS at StudentSuvidha.com

Paper Id: 120105 **Roll No:** | | | | | | | | | | | | |

4. Attempt any *one* part of the following: 10x1=10

a. Explain Inductive circuit & draws its phasor diagram. A coil having a resistance of 20 Ω and inductance of 0.75 H is connected in series .The whole circuit has been connected to a single phase 230-V, 50 Hz Supply. Calculate impedance, current, power factor, power and apparent power of the circuit

b.

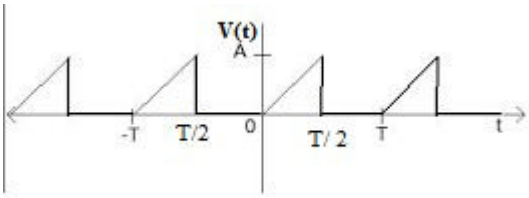

Find AVERAGE and RMS value for following waveform-

5. Attempt any *one* part of the following: 10x1=10

a. Explain essential parts in electrical instruments also explain principle of operation of moving iron instruments.

b. For a Star connected 3 phase balanced system. Prove that $V_L = \sqrt{3}V_{ph}$, $I_L = I_{ph}$. A 3 phase 400v supply is connected to 3 phase star connected balance load the line current is 30A Power consumed by load is 10kW find impedance of load, phase current, power factor.

6. Attempt any *one* part of the following: 10x1=10

a. A coil of 1000 turns is wound uniformly on an iron ring of mean circumference 50 cm and across sectional area 5 cm^2. Current 12 Amp is flowing through coil. Relative permeability of the material is 4000. Find (i) MMF (ii) Magnetizing force (iii) Total flux (iv) Reluctance.

b. Derive the max efficiency condition a single phase transformer. A single phase 100 KVA. 1100/230V, 50 Hz transformer has 95 % efficiency at .8 lagging power factors both at full load and also at half load. Determine iron and copper loss at full load for transformer. Classify the different types of transformer also Derive the EMF equation of a single phase transformer.

7. Attempt any *one* part of the following: 10x1=10

a. Explain working principle of 3 phase induction motor. A 3 phase 4 pole induction motor is connected to 3 phase 50Hz ac supply find

(i) Synchronous speed
(ii) The rotor speed when slip is 4%
(iii) Rotor frequency when rotor speed is 600 rpm

b. Draw & Explain speed torque characteristics of DC shunt Motor, DC Series Motor.

downloaded from StudentSuvidha.com

Download all NOTES and PAPERS at StudentSuvidha.com